Max/Min Puzzles in Geometry II†

James M Parks
Dept. of Math.
SUNY Potsdam
Potsdam, NY
parksjm@potsdam.edu
January 20, 2022

Abstract. In this paper we continue the investigation of finding the max/min polygons which can be inscribed in a given triangle. Here we are concerned with equilateral triangles. This may seem uninteresting or benign at first, but there are some surprises later.

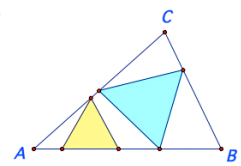

Figure 1

Recall *an inscribed polygon in a given triangle is a polygon which has all of its vertices on the triangle* [3]. Fig. 1 shows two examples of inscribed equilateral triangles in ΔABC [4].

The use of *Sketchpad** will be evident throughout the paper.

The first Puzzle is a quick investigation of equilateral triangles (*ET* for short).

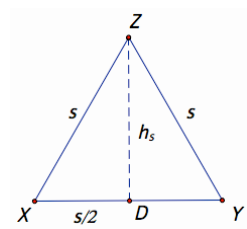

Figure 2

Puzzle 1. *If the sides of the ET ΔXYZ have known length s, determine the height h, and the area of ΔXYZ, denoted by (XYZ).*
If the height h of ET ΔXYZ is known, determine the length of the side s, and the area (XYZ).

Hint: The left and right hand sides of ΔXYZ are 30°-60°-90° triangles with sides $s/2$, s, and $h = s\sqrt{3}/2$.
Thus $(XYZ) = hs/2 = s^2\sqrt{3}/4$.
On the other hand, given h, the ratios $h/\sqrt{3} = s/2$ hold, by the above observation, hence $s = 2h\sqrt{3}/3$, and $(XYZ) = h^2\sqrt{3}/3$.

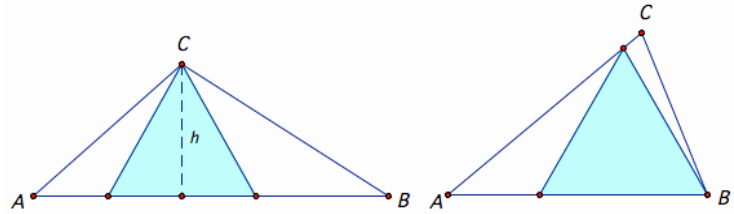

Figure 3a *Figure 3b*

Puzzle 2. *Show an inscribed ET of largest area in ΔABC, always share at least one vertex with ΔABC.*

By trial and error it can be shown that there are only two ways an *ET* of maximum area will fit in a given ΔABC. With its base on one side of the triangle and its upper vertex coinciding with the upper vertex of the given triangle, Fig. 3a, or with it's base on one side of the triangle and at least one of it's base vertices coinciding with one of the base vertices of the given triangle, Fig. 3b.
That one side of the largest *ET* must be on a side of the triangle is well known [5].

†Some of this material appeared in [4].
*All graphs were made with *Sketchpad v5.10 BETA*.

Observe that if the base angles of a side of ΔABC are both greater than $60°$, then there is no inscribed ET possible on that side (look at examples, or see Fig. 11).
In Fig. 3a notice that both base angles of ΔABC are less than $60°$, so the area of the largest ET for this side is determined by the height h of ΔABC. From *Puzzle 1*, $(ABC) = h^2\sqrt{3}/3$.
In Fig. 3b base angle B of ΔABC is greater than $60°$, and base angle A is less than $60°$, so it will take some additional calculating to compute the area of the largest ET for that side of ΔABC (see *Puzzles 3 & 4*).

Since we are looking for the inscribed ET of maximum area, if we can determine the largest ET for each side of the given triangle, then *the largest of these three is called the* ***max inscribed ET*** *of the triangle*, and *the smallest of these 3 is called the* ***min inscribed ET*** *of the triangle*.
By the results in *Puzzle 2* we know exactly where to look for the *max* and *min ETs*. We will see below that this makes our search much easier.

Consider an example, *Puzzle 3,* which illustrates Fig. 3b.

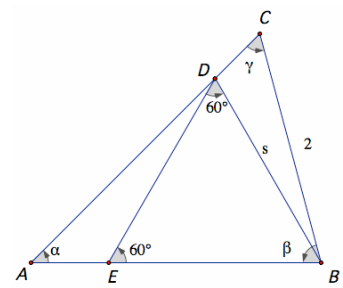

Figure 4

Puzzle 3. *Let ΔABC be the given triangle in Fig. 4 with $\alpha = 45°$, $\beta = 75°$, $\gamma = 60°$, and side a of length 2. If ΔBDE is the largest ET with base EB on side AB, and D on side AC. Compute s, the length of the side of ΔBDE, and the exact area of ΔBDE. Is ΔBDE the max inscribed ET in ΔABC?*

Hint: Drop a perpendicular from B to AC at M.
Then ΔMBC is a $30°$-$60°$-$90°$ triangle with $BM = \sqrt{3}$.
This means that $c = \sqrt{6}$, since ΔABM is a $45°$-$45°$-$90°$ triangle.
By the Law of Sines, $s = \sqrt{6}\sin 45°/\sin 75°$, since angle $BDA = 75°$.
Hence $(BDE) = s^2\sqrt{3}/4 \sim 1.392$.
For sides a, b construct a point F on AC such that $|FC| = 2$.
Then ΔBCF is an ET which is the largest ET on both sides a and b, and
$(BCF) = \sqrt{3} \sim 1.732$, by *Puzzle 1*.
So ΔBCF is the *max ET* in ΔABC.

The key to solving *Puzzle 3* was knowing that $\gamma = 60°$. But what if $\gamma \neq 60°$? How do we compute the area of ΔBDE in this case? Here's a way to compute the area of such an ET, Fig. 5.

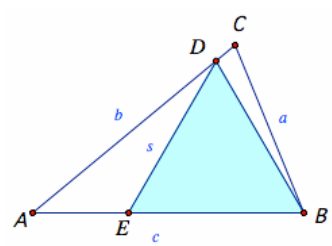

Figure 5

Puzzle 4. *Compute the area of the largest inscribed ET on side c of ΔABC, when $\alpha < 60°$, and $\beta > 60°$.*

Hint: By the Exterior Angle Theorem, angle $CDB = 60°+\alpha$.
By the Law of Sines, $s = a\sin\gamma/\sin(60°+\alpha)$.
But if h_b is the altitude of B to AC, then $\sin\gamma = h_b/a$, so $s = h_b/\sin(60° +\alpha)$.
So by *Puzzle 1*, $(BDE) = (h_b/\sin(60° +\alpha))^2\sqrt{3}/4$.

We will now determine the location of the max and min ETs for all triangles.
Also, *assume from here on that ΔABC is scalene, and in particular*
$\alpha > \beta > \gamma$ *iff* $a > b > c$, [2, Vol.1, Props. 18, 19].

By symmetry, any result we get under these assumptions will also hold for a triangle reflected about the vertical line through the mid-point of the base AB. So we need only consider those triangles with upper vertex C to the left of this vertical line. If C is on this line, then ΔABC is an isosceles triangle, which is a much simpler case to work with.

In the chart in Fig. 6, there is a list of examples generated on *GSP*.

The ratio of the area of the *ET* to the area of ΔABC is listed in the right-hand column, marked *Ratios,* as this makes it easier to compare the sizes of the areas of the *ETs*.
The bold **x** marks the side *a, b, c,* where the *max ET* is found, and the italic *x* marks the side where the *min ET* is found.
There are several patterns which can be observed here.
The general results are given in *Puzzle 5.* In each part of *Puzzle 5* an example(s) of triangles from this chart is given.

Angles α - β - γ	Sides: long/middle/short a	b	c	Ratios
70-65-45		*x*		*0.638*
"	**x**			**0.677**
80-65-35		*x*		*0.461*
"	**x**			**0.547**
90-70-20		*x*		*0.288*
"	**x**			**0.327**
90-80-10		*x*		*0.168*
"	**x**			**0.173**
75-60-45		*x*		*0.589*
"	**x**			**0.732**
90-60-30		*x*		*0.378*
"	**x**		**x**	**0.500**
100-60-20		*x*		*0.265*
"	**x**		**x**	**0.348**
90-50-40		*x*		*0.437*
"	**x**			**0.569**
110-40-30		*x*		*0.297*
"	**x**			**0.395**
120-35-25		*x*	*x*	*0.243*
"	**x**			**0.325**
130-30-20			*x*	*0.193*
"	**x**			**0.258**
140-25-15			*x*	*0.150*
"	**x**			**0.193**

Figure 6

Puzzle 5. *Given ΔABC, suppose the sides satisfy $a>b>c$. Show that the max ET is always on the long side a (a and c, when $\beta = 60°$), and the min ET is on:*

***A**. side c, when $120° < \alpha$; and sides b and c, when $\alpha=120°$;*
***B**. side b, when $60° < \alpha < 120°$, and $\beta < 60°$;*
***C**. side b, when $60° \leq \beta$.*

In Figures *7 - 10*, notice that all *3* largest *ETs* (*2 ETs* coincide in Fig.10) have vertex *A* in common. Then *ET* ΔGHA, on the long side *a*, is the *max ET*, since *JA* and *FA* are interior to it (a consequence of Euclid Prop. 19 [2]. Since ΔGHA and ΔAEF coincide when $\beta = 60°$, Fig. 10, the *max ET* is on both the long side *a* and the short side *c* for this case.
If $\beta > 60°$, Fig. 10, then $\alpha > \beta > 60°$, and $m\angle JAB > m\angle IBA$.
So $|HI| > |JA|$, by Euclid Prop. 19 [2], and ΔGHI is the *max ET* on the long side *a.*
These results coincide with what is observed in the chart, Fig.6.

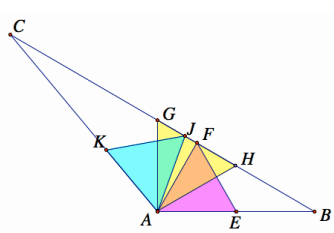

Figure 7

A. Fig. 7 shows a *130°-30°-20°* triangle with *ET* ΔGHA on the long side *a*, which is clearly the *max ET*. If you compare $|AJ|$ and $|AF|$ you will discover that ΔAEF is the *min ET*.
For the general case for $\alpha > 120°$, since $m\angle CAJ = 60° = m\angle FAB$, it follows that $m\angle AJC > m\angle AFB$. So, in ΔAJF, $s_b = |JA| > |FA| = s_c$, and the *min ET* is on the short side *c*.

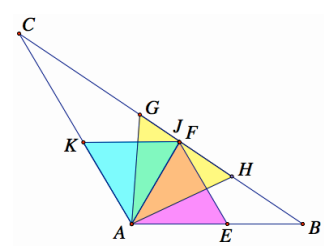

Figure 8

Fig. 8 shows a *120°-35°-25°* triangle with the *max ET*, ΔGHA, on the long side *a*.
From part **A.** above, it follows that ΔGHA is larger than the other two *ETs*, and that ΔAEF and ΔJKA are congruent.
For a general argument, if $\alpha = 120°$, then $s_b = |JA| = |FA| = s_c$, so ΔAEF and ΔAJK are congruent, and the *min ET* is on both the short side *c,* and the middle side *b*.

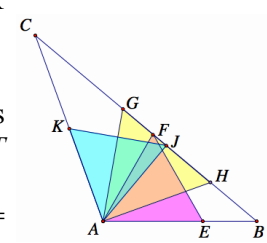

Figure 9

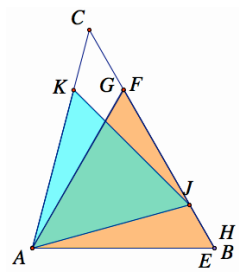

Figure 10

B. In the *110°-40°-30°* triangle, Fig. 9, the area of the *min ET,* ΔAJK on side *b*, is less in area than that of *ET* ΔAEF on side *c*, which is less in area than the *max ET* ΔGHA on side *a,* by comparing sides *AG, AF,* and *AJ*.
For a formal argument, the situation is similar to part **A,** since $m\angle CAJ = 60° = m\angle FAB$, so we have $m\angle AJC > m\angle AFB$. In ΔAJF it follows that $s_b = |JA| < |FA| = s_c$, and ΔAJK is the *min ET* on the middle side *b*.

C. In the *75°-60°-45°* triangle Fig. 10, the *ETs* on sides *c* and *a* coincide, and have sides of length *c*, while the *ET* ΔAJK has side $s_b < c$.
In general, if $\beta = 60°$, then ΔAEF and ΔGHA coincide. As *AJ* is interior to ΔAEF, $s_b = |JA| < |AE| = s_c = c$. This means the *min ET* is ΔAJK on the middle side *b*.

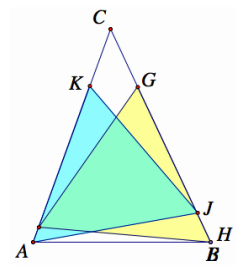

Figure 11

In the *70°-65°-45°* triangle, Fig.11, the length of the side of the *min ET*, ΔAJK on side *b*, is less than that of the *max* ET ΔGHI on side *a,* by comparing $|AJ|$ and $|IB|$.
For the general argument, suppose $\beta > 60°$, then $\alpha > \beta > 60°$, and by subtracting *60°* from α and β it follows that $m\angle JAB > m\angle IBA$. This means $s_a = |HI| > |JA| = s_b$, and ΔJKA is the *min ET* on the middle side *b*. There is no *ET* on side *c* in this case, as the base angles are greater than *60°*.

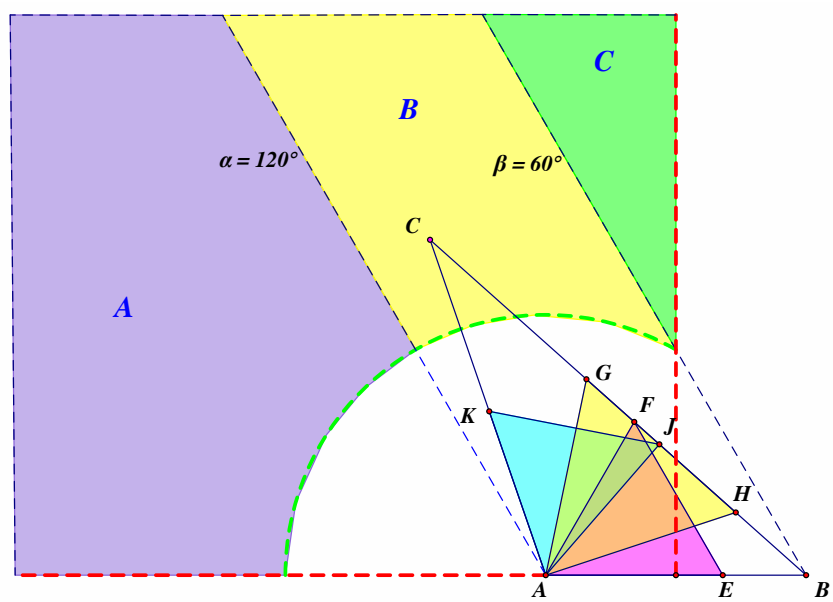

Figure 12

In Fig. 12 the graphs of the regions which correspond to Puzzles ***5A***, ***5B***, and ***5C***, are shown. The regions are labeled with the puzzle letter. A typical triangle is shown with vertex *C* in the region ***B***. Ignoring isosceles triangles, the dashed lines in red and green are off limits, as is the white circular area (recall it is assumed that *a>b>c*).
If *ETs* of largest area on side *c* are allowed, when vertex *C* is in region ***C***, there is a *wedged ET* (*WET* for short) [1], [4]. These are not inscribed *ETs* as defined above, since they do not have all *3* vertices on ΔABC, but they are the largest *ETs* on side *c*.
The term *wedged* is borrowed from Calabi [1].

The *new* results under this change will happen in ***Puzzle 5C***, for then a *WET* on the base side *c* of the triangle can be included, see Figures 11, 13.

5C.1. *Let ΔABC satisfy $60° \le \beta < 80°$, $60° < \alpha < 90°$, and $\alpha + \beta/2 < 120°$. Then the max WET is on the short side c, and the min WET is on the middle side b.*

5C.2. *In ΔABC, if we assume:*
i.) $60° < \beta < 80° < \alpha < 90°$, $\alpha/2 + \beta < 120°$, and $\alpha + \beta/2 \ge 120°$, then the min WET is on the middle side b, and the max WET is on both the short side c and the long side a, when $\alpha + \beta/2 = 120°$, and on the long side a, when $\alpha + \beta/2 > 120°$.
ii.) $75° < \beta < 90°$, $80° < \alpha < 90°$, and $\alpha/2 + \beta \ge 120°$, then the max WET is on the long side a, and the min WET is on the short side c, when $\alpha/2 + \beta > 120°$; and on the short side c and the middle side b, when $\alpha/2 + \beta = 120°$.

5C.3. *In ΔABC, if $60° < \beta < 90° < \alpha$, then the max WET is on the long side a, and the min WET is on:*

i.) the middle side b, when $\alpha/2 + \beta < 120°$, and on the short side c and the middle side b, when $\alpha/2 + \beta = 120°$,

ii.) the short side c, when $\alpha/2 + \beta > 120°$.

As might be expected, the arguments for these results are a little more involved than those given for Puzzles ***5A***, ***5B***, and ***5C*** above.
The following is an example of an argument for result ***5C.2i***.

Suppose $60° < \beta < 80° < \alpha < 90°$, $\alpha/2 + \beta < 120°$, $\alpha + \beta/2 = 120°$, and $20° < \gamma < 30°$, by the boundaries of the subregion. This means $90° < m\angle AEC = m\angle BGC < 100°$. Since $\beta < \alpha$, $m\angle EAB > m\angle GBA$, and $|GB| > |AE|$. So ΔBHG is a possible *max WET* on side *a*, and ΔAEF is a possible *min WET* on side *b*.

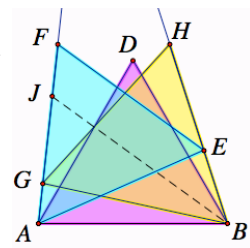

Figure 13

Let *BJ* be the angle bisector of β, *J* on *CA,* Fig. 13. Then $m\angle AJB = 60°$, since $\alpha + \beta/2 = 120°$. This also means $\gamma + \beta/2 = 60°$, by the Ext. Angle Th., so $m\angle CJB = 120° = m\angle CHG$, and $m\angle CGH = \beta/2$. But then $m\angle AGB = \alpha$, since $\alpha + \beta/2 = 120°$, so ΔABG is isosceles, and $c = |GB|$. Therefore ΔABD and ΔBHG are *max WETs* on sides *c* and *a*, resp., and ΔAEF is the *min WET* on side *b*.

On the other hand, if $60° < \beta < 80° < \alpha < 90°$, $\alpha/2 + \beta < 120°$, and $\alpha + \beta/2 > 120°$, then $15° < \gamma < 30°$ (check the conditions for $\alpha = 90°$), and as above ΔCAE and ΔCBG are similar, so $m\angle AGB = m\angle AEB$. Then $\alpha > \beta$ implies $\alpha + \beta/2 > \alpha/2 + \beta$, $m\angle EAB > m\angle GBA$, and $m\angle AEB > \beta$, so $|GB| > c > |AE|$. This means that ΔBHG is the *max WET* on side *a* and ΔAEF is the *min WET* on side *b*.
The argument for ***5C.2ii*** is analogous, but the angle α is bisected instead of angle β in this case. Also, a similar argument can be used in ***5C.3***.
The other cases for isosceles triangles with central angle less than $90°$ are contained in results ***5C.1***, and ***5C.2ii***.

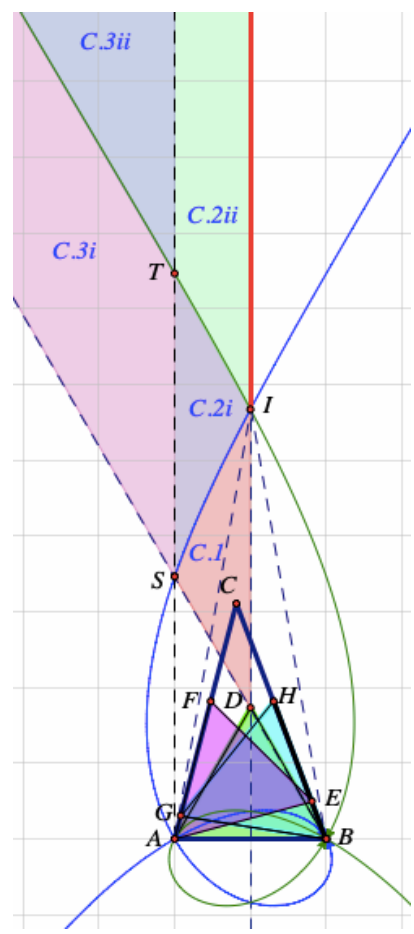

Figure 14

These new results for Part ***5C*** divide region ***C*** into subregions which correspond to each new result, Fig. 14.
The subregion ***C.2i*** is of particular interest, as two of the boundaries are the graphs of cubic equations, determined by the conditions on the angles in that part.
In region ***C.2ii***, if we have $\alpha/2 + \beta = 120°$, then $\gamma = 60° - \alpha/2$, so by the law of sines, if $c = 1$, then

$$b = \sin\beta/\sin\gamma = \sin(120° - \alpha/2)/\sin(60° - \alpha/2) = \sin(60° + \alpha/2)/\sin(60° - \alpha/2), \text{ [2].}$$

This is equivalent to the polar coordinate equation

$$r = \sin(60° + \theta/2)/\sin(60° - \theta/2), \text{ for } 80° < \theta < 90°,$$

where $A = (0, 0)$ is the polar pole, $B = (1, 0)$, $\theta = \alpha$, and *AB* is on the polar axis.
Changing this equation to rectangular coordinates by the usual method, determines the associated cubic equation:

$$\sqrt{3}x^3 + x^2(y - 2\sqrt{3}) + \sqrt{3}x(y^2 + 1) + y^3 - 2\sqrt{3}y^2 - y = 0.$$

The graph of this curve (green) is the lower bound of region ***C.2ii*** and the upper bound of region ***C.2i***.

Similarly, the lower bound of region ***C.2i*** which is the upper bound of region ***C.1*** satisfies the condition $\alpha + \beta/2 = 120°$, so $\gamma = 60° - \beta/2$. By the law of sines, if $c = 1$, then

$$b = \sin\beta/\sin\gamma = \sin(240° - 2\alpha)/\sin(\alpha - 60°).$$

The corresponding polar coordinates equation is $r = \sin(240° - 2\theta)/\sin(\theta - 60°)$, for $80° < \theta < 90°$.
In rectangular coordinates this corresponds to the cubic equation:

$$\sqrt{3}x^3 - x^2(y + \sqrt{3}) + x(\sqrt{3}y^2 + 2y) + \sqrt{3}y^2 - y^3 = 0.$$

The graph of this curve (blue) is the lower bound of region ***C.2i***, and the upper bound of region ***C.1***.

The two cubic curves are symmetric about the vertical line through points *D* and *I*. The point labeled *I* is the upper vertex of the "Calabi" triangle in Puzzle 6, and also a point where the *2* cubics intersect [4].

It is obvious if ΔABC is itself an *ET*, then all inscribed *ETs* of largest area will coincide with ΔABC. From our analysis above this is the only triangle where the 3 largest inscribed *ETs* are equal.

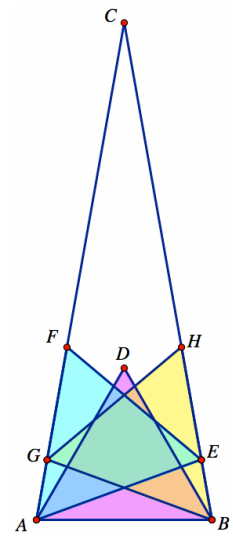

Figure 15

References

However, if *WETs* are admitted, then a new possibility exists, Fig. 15.

Puzzle 6. *If ΔABC is isosceles with base angles of 80°, show that the largest WETs on sides a, b, and c are congruent.*

Hint: If $\alpha = \beta = 80°$, then $\gamma = m\angle EAB = m\angle GBA = 20°$.
So, $m\angle AEB = m\angle BGA = 80°$.
Then, triangles ΔABE and ΔABG are isosceles, $|GB| = c = |AE|$, and all *3* largest *WETs* ΔABD, ΔAEF, and ΔBGH, are congruent, Fig. 15.

1. E. Calabi, *Outline of Proof Regarding Squares Wedged in Triangles,* http://www.mit.edu/~sfinch/calabi.html
2. T. Heath, *EUCLID, The Thirteen Books of THE ELEMENTS*, Vol. 1, 2nd ed., Dover, 1956.
3. J. Parks, *Max/Min Puzzles in Geometry*, arXiv: 2201.02050v3.
4. _____, *Inscribing ETs in Triangles,* NYSMTJ, Vol. 63, No. 2, 2013.
5. K. A. Post, *Triangle in a triangle: on a problem of Steinhaus*, Geom. Dedicata 45 (93) 115-20.