arXiv:2208.13477v2 [math.CO] 30 Aug 2022

EXTREMAL PLANAR GRAPHS WITH NO CYCLES OF PARTICULAR LENGTHS

ERVIN GYŐRI, XIANZHI WANG, AND ZEYU ZHENG

Abstract. In this paper we estimate the planar Turán number $\mathrm{ex}_{\mathcal{P}}(n, H)$ of some graphs H, i.e., the maximum number of edges in a planar graph G of n vertices not containing H as a subgraph. We give a new, short proof when $H = C_5$, and study the cases when G is bipartite or triangle-free and H is a short even cycle. The proofs are mostly new applications or variants of the "contribution method" introduced by Ghosh, Győri, Martin, Paulos and Xiao in [2].

1. Introduction

All graphs considered in this paper are finite, undirected and simple. We denote the vertex and the edge sets of a graph G by $V(G)$ and $E(G)$, respectively, and the number of vertices and edges by v_G and e_G, respectively,. The degree of a vertex v is denoted by $d(v)$, and the minimum degree of a vertex in G is denoted by $\delta(G)$. If G is planar, we denote the set of its faces by $F(G)$, and we denote the number of its faces by f_G. Usually, we deal with 2-connected graphs, and the length of f is denoted by $l(f)$ as in [5].

The classical problem in extremal graph theory is to determine the value of Turán number $\mathrm{ex}(n, H)$, which is the maximum number of edges in a graph of n vertices not containing H as a subgraph. The study of planar Turán number $\mathrm{ex}_{\mathcal{P}}(n, H)$, initiated by Dowden in 2016 [1], is a variant of Turán-type problem. The planar Turán number $\mathrm{ex}_{\mathcal{P}}(n, H)$ is the maximum number of edges in a planar graph of n vertices without H as a subgraph. He determined the planar Turán number of C_4 and C_5 in that paper. Later in 2019, Lan and Shi determined the planar Turán number of Θ_4 and Θ_5 in [4].

In 2020, Ghosh, Győri, Martin, Paulos and Xiao introduced the triangular block contribution method in [2], a "slight extension" of the discharging method, which is a useful tool to determine the value of $\mathrm{ex}_{\mathcal{P}}(n, C_6)$. Using this technique, we first provide a short proof of

Theorem 1.1 (Dowden[1])**.**

$$\mathrm{ex}_{\mathcal{P}}(n, C_5) \leq \frac{12n - 33}{5}$$

for all $n \geq 11$.

We've also found a new extremal construction showing sharpness of Theorem 1.1 by means of our proof technique.

Then, we introduce a similar method regarding quadrangular blocks. Using this method, we first study the maximum number of edges in bipartite planar graphs without C_6. Although $K_{2,n-2}$ is a trivially maximum construction since it reaches the maximum number of edges, and it does not contain any cycle other than C_4. However, it is a very special graph that has a lot of degree 2 vertices. Therefore, we include the number of degree 2 vertices in the upper bound of edges. Also, we would like to avoid triviality from $K_{2,n-2}$-like configurations by deleting degree 2 vertices whose two neighbors both have degree greater than 3 as long as each deletion does not create new degree 2 vertices.

Theorem 1.2. *Let G be a C_6-free planar bipartite graph on n vertices. Then $\delta(G) \leq 2$, and if any degree 2 vertex v in G has a neighbor of degree at most 3, then*

$$e_G \leq \frac{3}{2}n + \frac{1}{2}k + \frac{1}{4}e_{2,3} - 4,$$

for all $n \geq 6$, where k is the number of degree 2 vertices in G and $e_{2,3}$ is the number of edges xy in G such that $d(x) = 2$ and $d(y) = 3$.

Based on our proof technique, We've found constructions for infinitely many graphs showing sharpness of Theorem 1.2.

This method also allows us to prove some other results:

Theorem 1.3. *Let G be a C_8-free planar bipartite graph with $\delta(G) \geq 3$ on n vertices. Then*

$$e_G \leq \frac{5}{3}n - \frac{10}{3}.$$

The equality holds for infinitely many integers n.

Theorem 1.4. *Let G be a planar bipartite graph on n vertices which does not contain C_8 or C_{10} and let $\delta(G) \geq 3$. Then*

$$e_G \leq \frac{18}{11}n - \frac{84}{11}.$$

The equality holds for infinitely many integers n.

Theorem 1.5. *Let G be a C_6-free triangle-free planar graph with $\delta(G) \geq 3$ on n vertices. Then*

$$e_G \leq \left\lfloor \frac{9}{5}n - 4 \right\rfloor.$$

The equality holds for infinitely many integers n.

Theorem 1.6. *Let G be a C_8-free triangle-free planar graph with $\delta(G) \geq 3$ on n vertices. Then*

$$e_G \leq \frac{81}{44}n - \frac{105}{22}.$$

2. A new proof of Theorem 1.1

2.1. Definitions and preparatory propositions.

Definition 2.1. Let G be a plane graph. For an edge $e \in E(G)$, if it's not contained in any of the 3-faces of G, then we call it a **trivial triangular block**. Otherwise, we perform the following algorithm to construct a **triangular block** B.

$B \leftarrow (V(e), e)$;
while *there exists an edge in B such that it is in a bounded 3-face of G which is not contained in B* **do**
  add all the edges of such bounded 3-faces to B;
end
Output B;

Notice that the resulting triangular block does not depend on the choice of starting edge as long as the starting edge is in the triangular block.

Now, we show that there are only four possible kinds of blocks in a C_5-free plane graph. This needs the following proposition.

Proposition 2.2. *A triangular block in a C_5-free plane graph contains at most 4 vertices.*

Proof. Consider a triangular block having more than 4 vertices. By the definition of triangular blocks, it must be initiated from two adjacent 3-faces sharing one common edge. The only way to attach another 3-face to it while not creating a C_5 or multiple edges is to add an edge so that the triangular block becomes a K_4. Now adding a 3-face in any other manner would create a C_5.

□

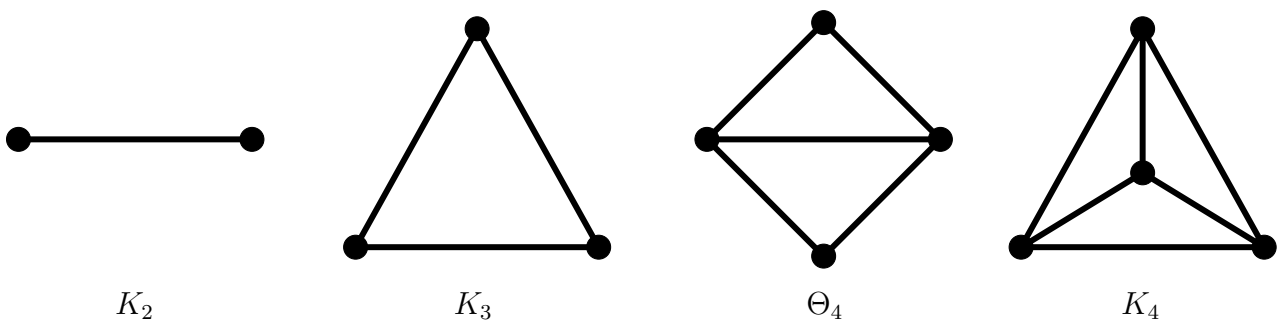

FIGURE 1. All the possible triangular blocks

Now we describe all the possible triangular blocks. As shown in Figure 1, other than the trivial triangular block K_2, there is one triangular block on 3 vertices K_3 and two triangular blocks on 4 vertices K_4 and Θ_4.

Definition 2.3. Let G be a plane graph and B be a triangular block.

(1) A vertex in G is called a **triangular block junction vertex** if it's contained in at least two different triangular blocks in G.
(2) A vertex or an edge of B is called **triangular block exterior** if it lies on the boundary of the exterior face of B and it's called **triangular block interior** otherwise. A face is called **triangular block exterior** if it is not contained by B while it has at least one common edge with B and it's called **triangular block interior** if it's contained by B.

In this section, for the sake of brevity in expression, **triangular junction vertex** is abbreviated as **junction vertex**, **triangular block exterior** is abbreviated as **exterior** and **triangular block interior** is abbreviated as **interior**.

Definition 2.4. Let G be a plane graph and B is a triangular block in G. We denote the contribution to the vertex number of a vertex v in B by $n_B(v)$, and define it as

$$n_B(v) = \frac{1}{\#\ \textit{triangular blocks in } G \textit{ containing } v}.$$

The contribution of B to the vertex number is defined as

$$v(B) = \sum_{v \in V(B)} n_B(v).$$

By definition we have

$$v_G = \sum_{v\in V(G)} 1 = \sum_{v\in V(G)} \sum_{B\ni v} n_B(v) = \sum_{B\in\mathcal{T}} \sum_{v\in V(B)} n_B(v) = \sum_{B\in\mathcal{T}} v(B),$$

where $\mathcal{T}$ is the family of all triangular blocks in G.

We define the contribution of B to the edge number as the number of edges in B, and we denote it by $e(B)$. Since the triangular blocks are edge-disjoint by definition, and each edge in G is included in a triangular block, we have

$$e_G = \sum_{B\in\mathcal{T}} e(B).$$

Each face in G is either an interior face of a unique triangular block or an exterior face of some triangular blocks. We denote the interior faces in G by $F_I(G)$ and we denote the exterior faces in G by $F_E(G)$. For an exterior face f, if its boundary contains exactly two consecutive exterior edges of a triangular block B that is a K_4, we replace them by the other exterior edge of B to get a smaller cycle. We do this as long as the cycle still contains two consecutive exterior edges from the same K_4 triangular block. We call the resulting cycle **exterior pseudoface** and denote it by C_f and its length by $l'(f)$. A similar concept can be found in [3] as face **refinement**.

Remark. Observe that if there is no triangular block being K_4 satisfying the previous description, an exterior pseudoface is just a face in the ordinary sense.

Definition 2.5. Let G be a plane graph and B is a triangular block in G. For each exterior edge e of B, we denote its contribution to the face number in B by $f_B(e)$. Note that e can be the edge of at most two exterior faces, we define it as follows.

(1) If e is the only edge of a K_2 triangular block and it's contained in the boundary of two exterior faces f_1 and f_2, then let $f_B(e) = 1/l'(f_1) + 1/l'(f_2)$.
(2) If two consecutive exterior edges e_1, e_2 of a K_4 triangular block B are contained in the boundary of the same exterior face f, then let $f_B(e_1) + f_B(e_2) = 1/l'(f)$.
(3) Otherwise, let $f_B(e) = 1/l'(f)$ where f is the exterior face containing e.

The contribution of B to the face number is defined as

$$f(B) = \#\ \textit{interior faces in } B\ + \sum_{\substack{e \textit{ is an} \\ \textit{exterior edge} \\ \textit{of } B}} f_B(e).$$

By definition we have

$$\begin{aligned} f_G &= \sum_{f\in F(G)} 1 = \sum_{f\in F_I(G)} 1 + \sum_{f\in F_E(G)} 1 = \sum_{B\in\mathcal{T}} \#\ \textit{interior faces in } B + \sum_{f\in F_E(G)} \frac{l'(f)}{l'(f)} \\ &= \sum_{B\in\mathcal{T}} \#\ \textit{interior faces in } B + \sum_{B\in\mathcal{T}} \sum_{\substack{e \textit{ is an} \\ \textit{exterior edge} \\ \textit{of } B}} f_B(e) = \sum_{B\in\mathcal{T}} f(B) \end{aligned}$$

2.2. **Proof of Theorem 1.1.**

We may assume that $\delta(G) \geq 3$ and G is 2-connected. For other graphs not satisfying this assumption, technical details can be found in [1]. Now our goal is the following theorem:

Theorem 2.6. *Let G be a 2-connected C_5-free planar graph with $\delta(G) \geq 3$ on n vertices. Then*

$$e_G \leq \frac{12n - 33}{5}.$$

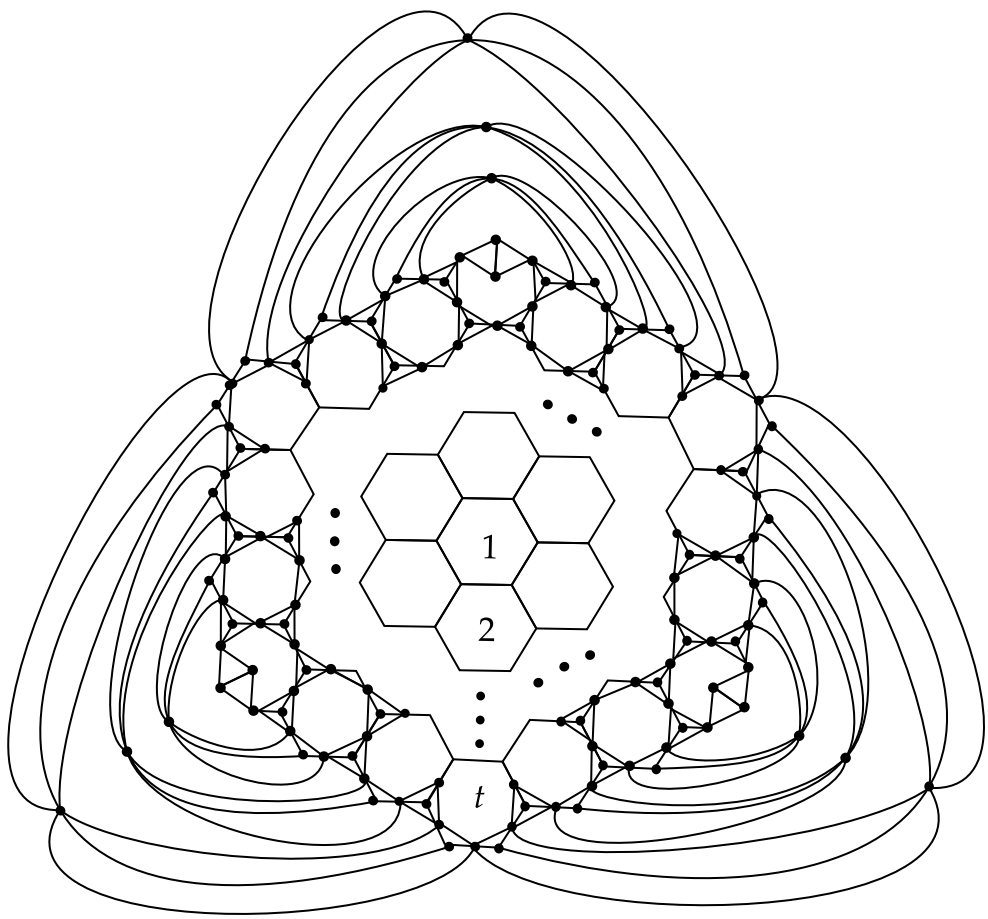

FIGURE 2. New Extremal Construction of Theorem 1.1.

The extremal construction below shows that the bound in Theorem 2.6 is sharp. In the extremal construction, there are $15t^2 - 6$ vertices and $36t^2 - 21$ edges, which satisfy that $e_G = (12v_G - 33)/5$.

Remark. This construction comes from the proof of Lemma 2.8. In the extremal graph, each triangular block has 0 "contribution".

The following proposition is useful in the proof.

Proposition 2.7. *Let G be a 2-connected C_5-free plane graph with $\delta(G) \geq 3$ and B is a nontrivial triangular block, then its exterior pseudofaces have length at least 6.*

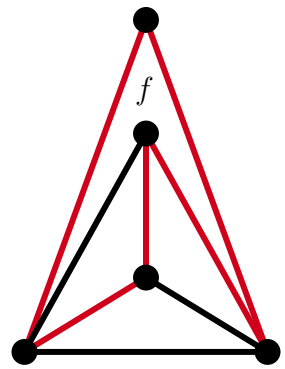

FIGURE 3. Exterior pseudoface of K_4 of length 3 would create a C_5

Proof. Denote this pseudoface by C_f. C_f cannot have length 3. If C_f is an exterior face in the ordinary sense, then by definition of triangular blocks, C_f cannot be of length 3. Otherwise, C_f together with the K_4 would create a C_5 as shown in Figure 3. C_f cannot have length 4, since together with an interior face sharing only one edge with C_f, it would create a C_5. C_f cannot have length 5 since G is C_5-free. Therefore, we know that each exterior pseudoface has length at least 6.

□

Now we show that the following lemma finishes the proof of Theorem 2.6.

Lemma 2.8. *Let G be a 2-connected C_5-free plane graph on n vertices with $\delta(G) \geq 3$. Any triangular block in G satisfies*

$$9v(B) - 23e(B) + 33f(B) \leq 0.$$

Once we have proved this, we have

$$9v_G - 23e_G + 33f_G = \sum_{B \in \mathcal{T}} (9v(B) - 23e(B) + 33f(B)) \leq 0.$$

Combining this with Euler's formula $v_G - e_G + f_G = 2$ finishes the proof.

Proof. We do casework to proceed with the proof. We distinguish the cases according to B.

Case 1: B is K_2.

Consider the two exterior pseudofaces of B. We distinguish two cases.

(i) If there exists one exterior pseudoface C_f of B that is a 4-face, by Proposition 2.7, we know that any of the triangular blocks having C_f as an exterior face must be a K_2. Note that we have assumed $\delta(G) \geq 3$, we know that each junction vertex of B is shared by at least three triangular blocks. This gives $v(B) \leq 1/3 + 1/3 = 2/3$ and note that the other pseudoface has length at least 4, we have $f(B) \leq 1/4 + 1/4 = 1/2$. With $e(B) = 1$, we have $9v(B) - 23e(B) + 33f(B) \leq -1/2$.

(ii) If both exterior pseudofaces have length greater than 4, then since G is C_5-free, they must have length at least 6, which gives $f(B) \leq 1/6 + 1/6 = 1/3$. Since $\delta(G) \geq 3$, both vertices of B must be junction vertices, so we have $v(B) \leq 1/2 + 1/2 = 1$. With $e(B) = 1$, we have $9v(B) - 23e(B) + 33f(B) \leq -3$.

Case 2: B is K_3.

Since $\delta(G) \geq 3$, each vertex of B must be a junction vertex. This gives $v(B) \leq 3/2$. Note that G is C_5-free and by Proposition 2.7, each exterior pseudoface of B have length at least 6, so $f(B) \leq 1 + 3/6 = 3/2$. With $e(B) = 3$, we have $9v(B) - 23e(B) + 33f(B) \leq -6$.

Case 3: B is Θ_4.

Note that two of the exterior vertices in B have degree 2, so they must be junction vertices, which implies $v(B) \leq 2 + 2/2$. By Proposition 2.7 we know that the exterior pseudofaces has length at least 6, which gives $f(B) \leq 2 + 4/6$. With $e(B) = 5$, we have $9v(B) - 23e(B) + 33f(B) \leq 0$.

Case 4: B is K_4.

Since G is 2-connected, B has at least two junction vertices, otherwise either B is the whole graph which contradicts the fact that $n \geq 11$, or the unique junction vertex of B would be a cut vertex, a contradiction. Now we consider two different scenarios.

(i) There are 2 junction vertices in B. In this case, we have $v(B) \leq 2 + 2/2$. Note that in this case, two consecutive exterior edges are contained in the boundary of a same exterior face, by Definition 2.5 and Proposition 2.7 we know that $f(B) \leq 3 + 2/6$. With $e(B) = 6$, we have $9v(B) - 23e(B) + 33f(B) \leq -1$.
(ii) All 3 are junction vertices. In this case, we have $v(B) \leq 1 + 3/2$. By Proposition 2.7 we know $f(B) \leq 3 + 3/6$. With $e(B) = 6$, we have $9v(B) - 23e(B) + 33f(B) \leq 0$.

□

3. Quadrangular blocks

Definition 3.1. Let G be a plane graph. For an edge $e \in E(G)$, if it's not contained in any of the 4-faces of G, then we call it a **trivial quadrangular block**. Otherwise, we perform the following algorithm to construct a **quadrangular block** B.

$B \leftarrow (V(e), e)$;
while *there exists an edge in B such that it is in a bounded 4-face of G which is not contained in B* **do**
| add all the edges of such bounded 4-faces to B;
end
Output B;

Notice that the resulting quadrangular block does not depend on the choice of starting edge as long as the starting edge is in the quadrangular block.

Definition 3.2. Let G be a plane graph and B be a quadrangular block.

(1) A vertex in G is called a **quadrangular block junction vertex** if it's contained in at least two different quadrangular blocks in G.
(2) A vertex or an edge of B is called **quadrangular block exterior** if it lies on the boundary of B and it's called **quadrangular block interior** otherwise. A face is called **quadrangular block exterior** if it is not contained by B while it has at least one common edge with B and it's called **quadrangular block interior** if it's contained by B.

In the following part of the paper, for the sake of convenience in expression, **quadrangular junction vertex** is abbreviated as **junction vertex**, **quadrangular block exterior** is abbreviated as **exterior** and **quadrangular block interior** is abbreviated as **interior**.

Definition 3.3. Let G be a plane graph and B is a quadrangular block in G. We denote the contribution to the vertex number of a vertex v in B by $n_B(v)$, and define it as

$$n_B(v) = \frac{1}{\#\ \textit{of quadrangular blocks in } G \textit{ containing } v}.$$

The contribution of B to the vertex number is defined as

$$v(B) = \sum_{v \in V(B)} n_B(v).$$

By definition we have

$$v_G = \sum_{v \in V(G)} 1 = \sum_{v \in V(G)} \sum_{B \ni v} n_B(v) = \sum_{B \in \mathcal{Q}} \sum_{v \in V(B)} n_B(v) = \sum_{B \in \mathcal{Q}} v(B),$$

where $\mathcal{Q}$ is the family of all quadrangular blocks in G.

We define the contribution of B to the edge number as the number of edges in B and denote it by $e(B)$. Since the quadrangular blocks are edge-disjoint by definition and each edge in G is included in a quadrangular block, we have

$$e_G = \sum_{B \in \mathcal{Q}} e(B).$$

Each face in G is either an interior face of a unique quadrangular block or an exterior face of some quadrangular blocks. We denote the interior faces in G by $F_I(G)$ and we denote the exterior faces in G by $F_E(G)$.

Definition 3.4. Let G be a plane graph and B is a quadrangular block in G. For each exterior edge e of B, we denote its contribution to the face number in B by $f_B(e)$. Note that e can be the edge of at most two exterior faces, we define it as follows.

(1) If e is contained in the boundary of two exterior faces f_1 and f_2 (i.e., e is K_2 the trivial quadrangular block), then let $f_B(e) = 1/l(f_1) + 1/l(f_2)$.
(2) Otherwise, let $f_B(e) = 1/l(f)$ where f is the exterior face containing e.

The contribution of B to the face number is defined as

$$f(B) = \#\ \textit{interior faces in } B\ + \sum_{e \textit{ is an exterior edge of } B} f_B(e).$$

By definition we have

$$\begin{aligned} f_G &= \sum_{f \in F(G)} 1 = \sum_{f \in F_I(G)} 1 + \sum_{f \in F_E(G)} 1 = \sum_{B \in \mathcal{Q}} \#\ \textit{interior faces in } B + \sum_{f \in F_E(G)} \frac{l(f)}{l(f)} \\ &= \sum_{B \in \mathcal{Q}} \#\ \textit{interior faces in } B + \sum_{B \in \mathcal{Q}} \sum_{e \textit{ is an exterior edge of } B} f_B(e) = \sum_{B \in \mathcal{Q}} f(B) \end{aligned}$$

4. Quadrangular blocks in bipartite graphs

All graphs considered in this section are bipartite planar graphs. Since a bipartite graph does not contain odd cycles, each face is a face with even number of edges.

4.1. C_6-free graphs.

In this section, we prove

Theorem 1.2. *Let G be a C_6-free planar bipartite graph on n vertices. Then $\delta(G) \leq 2$, and if any degree 2 vertex v in G has a neighbor of degree at most 3, then*

$$e_G \leq \frac{3}{2}n + \frac{1}{2}k + \frac{1}{4}e_{2,3} - 4,$$

for all $n \geq 6$, where k is the number of degree 2 vertices in G and $e_{2,3}$ is the number of edges xy in G such that $d(x) = 2$ and $d(y) = 3$.

4.1.1. *Extremal construction showing sharpness.*

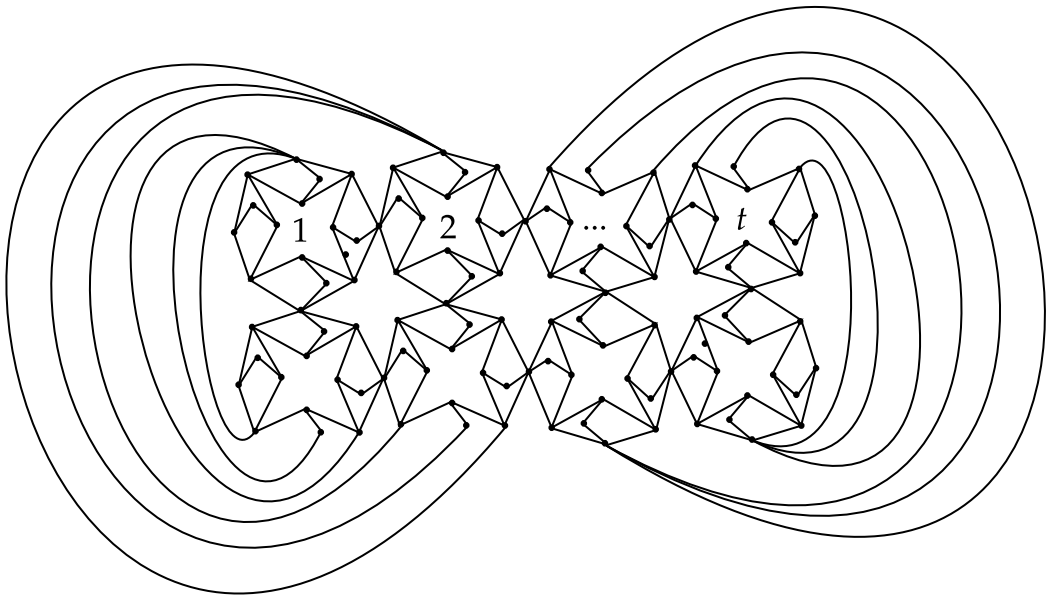

FIGURE 4. The extremal construction of Theorem 1.2

The extremal construction below shows that the bound in Theorem 1.2 is sharp.

In Figure 4, there are $28t + 2$ vertices, $48t$ edges, $8t$ degree 2 vertices, and $8t + 4$ edges joining a degree 2 vertex and a degree 3 vertex, which satisfy that $e_G = 3v_G/2 + k/2 + e_{2,3}/4 - 4$.

Remark. This construction comes from the proof of Lemma 4.5. In the extremal graph, each quadrangular block has 0 "contribution".

4.1.2. *Preparatory propositions.*

Proposition 4.1. *Let G be a C_6-free planar bipartite graph on n vertices. Then $\delta(G) \leq 2$.*

Proof. Denote the number of degree i vertices by n_i. Suppose the contrary that $\delta(G) \geq 3$, we will have

$$n = \sum_{i \geq 3} n_i$$

We now assign charge 1 to each face and perform the following discharging method: we discharge $1/l(f)$ to the edges of each face f.

Note that G is C_6-free and $\delta(G) \geq 3$, we know that 4-faces cannot be adjacent to each other. So, each edge can receive charge at most $1/4 + 1/8 = 3/8$. Consider any degree 3 vertex u, we know that it's not possible for all the three edges incident to u to receive charge $3/8$ as it's not possible for the three edges simultaneously having one side as a 4-face and an 8-face on the other side. Therefore, an upper bound of the total charge for three edges incident to a common degree 3 vertex is $3/8 + 3/8 + 1/4$, which means two of the faces between the two edges are 8-faces and one is a 4-face.

We double count the total charge. Since each face receives charge 1 originally, we know that the total charge is f_G. On the other hand, after the discharging, for any vertex v having degree $d(v) > 3$, the edges incident to it will have total charge at most $d(v) \cdot 3/8$ while for any degree 3 vertex the edges incident to it will have total charge at most $3/8 + 3/8 + 1/4 = 1$. Because each edge is incident to exactly two vertices, take the sum of the upper bound for all vertices we have the total charge is at most $(n_3 + 3/8 \cdot \sum_{i\geq 4} in_i)/2$.

Thus, by Euler's formula we have

$$4 - 2\sum_{i\geq 3} n_i + \sum_{i\geq 3} in_i = 4 - 2v_G + 2e_G = 2f_G \leq n_3 + \frac{3}{8}\sum_{i\geq 4} in_i,$$

which implies

$$4 \leq \frac{3}{8}\sum_{i\geq 4} in_i + 2\sum_{i\geq 4} n_i - \sum_{i\geq 4} in_i = \sum_{i\geq 4}(2 - \frac{5}{8}i)n_i.$$

While note that $2 - i \cdot 5/8 < 0$ for $i \geq 4$, a contradiction. Thus, we know that $\delta(G) \leq 2$. □

To prove the theorem, we only need to consider the case that each degree 2 vertex has at least one neighbor of degree at most 3. Otherwise, we can perform induction on the number of such vertices by simply deleting one such vertex from the graph. Also, we can suppose that $\delta(G) = 2$, because if $\delta(G) = 2$, we can recursively eliminate degree 1 vertices and do induction. We can suppose the graph is connected because otherwise we can consider the inequality on the components separately and sum them up to get an even better bound.

Proposition 4.2. *Let G be a C_6-free bipartite plane graph and each degree 2 vertex of it has at least one neighbor of degree at most 3. A quadrangular block in G contains at most 5 vertices.*

Proof. For a quadrangular block which contains more than 5 vertices, it must be initiated from two adjacent 4-faces by the generating algorithm of quadrangular blocks. If the two 4-faces share only one edge then this gives a 6-cycle. If the two 4-faces share two edges then it is a $K_{2,3}$. Adding another 4-face to it would create either a C_6, or a degree 2 vertex which has both neighbors of degree more than 3. We get a contradiction in both cases. □

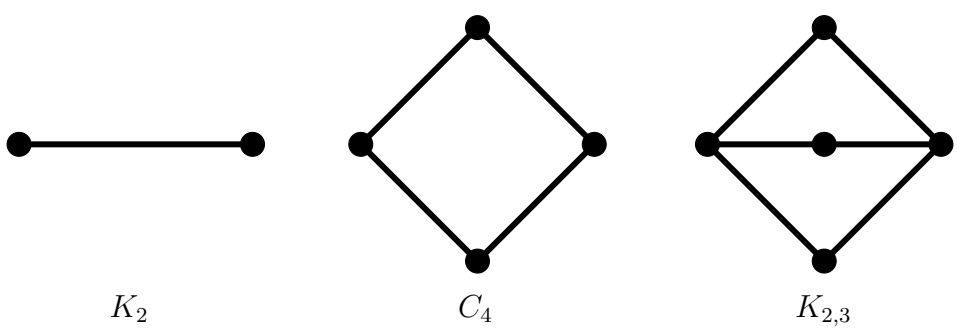

FIGURE 5. All the possible quadrangular blocks in G

Now we describe all the possible quadrangular blocks in G. As shown in Figure 5, other than the trivial quadrangular block K_2, there is one 4-vertex quadrangular block C_4 and one 5-vertex quadrangular block $K_{2,3}$.

Definition 4.3. Let G be a C_6-free bipartite plane graph and each degree 2 vertex of it has at least one neighbor of degree at most 3, B is a quadrangular block in G. We denote the contribution of v to the number

of degree 2 vertices by $k_B(v)$, and define it as

$$k_B(v) = \begin{cases} 1/\#\ \textit{quadrangular blocks in } G \textit{ containing } v & d(v) = 2 \\ 0 & d(v) \neq 2 \end{cases}.$$

The contribution of B to the number of degree 2 vertices is defines as

$$k(B) = \sum_{v \in V(B)} k_B(v).$$

By definition we have

$$k = \sum_{v \in V(G)} 1 = \sum_{v \in V(G)} \sum_{B \ni v} k_B(v) = \sum_{B \in \mathcal{Q}} \sum_{v \in V(B)} k_B(v) = \sum_{B \in \mathcal{Q}} k(B),$$

where k is the number of degree 2 vertices in G.

We define the contribution of B to $e_{2,3}$ as the number of edges in B such that one vertex of the edge has degree 2 and the other has degree 3 and we denote the contribution by $e_{2,3}(B)$. Since the quadrangular blocks form a partition of the edge set of G, we have

$$e_{2,3} = \sum_{B \in \mathcal{Q}} e_{2,3}(B),$$

where $e_{2,3}$ is the number of edges in G such that one vertex of the edge has degree 2 and the other has degree 3.

The following proposition is useful in the proof:

Proposition 4.4. *Let G be a C_6-free bipartite plane graph with $\delta(G) = 2$, then each exterior face of any quadrangular block B in G has length at least 8.*

Proof. Since G is bipartite, G only has even faces. By definition of quadrangular blocks we know that exterior faces cannot be 4-faces. Since G is C_6-free, we deduce that each exterior face has length at least 8. □

4.1.3. *Proof of Theorem 1.2.*

Our main target here is to show that

Lemma 4.5. *Let G be a C_6-free bipartite plane graph on n vertices, $\delta(G) = 2$, and each degree 2 vertex of it has at least one neighbor of degree at most 3. Let k be the number of degree 2 vertices in G and $e_{2,3}$ be the number of edges in G such that one vertex of the edge has degree 2 and the other has degree 3. Any quadrangular block B in G satisfies*

$$2v(B) - 4e(B) + 8f(B) - 2k(B) - e_{2,3}(B) \leq 0.$$

Once we have proved this, we have

$$2v_G - 4e_G + 8f_G - 2k - e_{2,3} = \sum_{B \in \mathcal{Q}} (2v(B) - 4e(B) + 8f(B) - 2k(B) - e_{2,3}(B)) \leq 0.$$

Combining this with Euler's formula $v_G - e_G + f_G = 2$ finishes the proof.

Proof. We do casework to proceed with the proof. We distinguish the cases according to B.

Case 1: B is K_2.

Since $\delta(G) = 2$, each vertex of B must be a junction vertex. This gives $v(B) \leq 1/2 + 1/2 = 1$. By Proposition 4.4, we know that $f(B) \leq 1/8 + 1/8$ since each exterior face has length at least 8. With $e(B) = 1$, we have $2v(B) - 4e(B) + 8f(B) - 2k(B) - e_{2,3}(B) \leq 2v(B) - 4e(B) + 8f(B) \leq 0$.

Case 2: B is C_4.

Since G is connected, we know that there is at least one junction vertex in B other than the trivial case that C_4 is the whole graph. By Proposition 4.4, we always have $f(B) \leq 1 + 4/8$. There are four different scenarios.

(i) There's 1 junction vertex in B. In this case, we have $v(B) \leq 3 + 1/2$. Since the other three exterior vertices are not junction vertices, we know that they are of degree 2, so $k(B) = 3$. With $e(B) = 4$ and $f(B) \leq 1+4/8$, we have $2v(B)-4e(B)+8f(B)-2k(B)-e_{2,3}(B) \leq 2v(B)-4e(B)+8f(B)-2k(B) \leq -3$.
(ii) There are 2 junction vertices in B. In this case, we have $v(B) \leq 2+2/2$. There are two vertices of degree 2 so $k(B) = 2$. With $e(B) = 4$ and $f(B) \leq 1+4/8$, we have $2v(B) - 4e(B) + 8f(B) - 2k(B) - e_{2,3}(B) \leq 2v(B) - 4e(B) + 8f(B) - 2k(B) \leq -2$.
(iii) There are 3 junction vertices in B so $v(B) \leq 1 + 3/2$. There is one vertex of degree 2 so $k(B) = 1$. With $e(B) = 4$ and $f(B) \leq 1 + 4/8$, we have $2v(B) - 4e(B) + 8f(B) - 2k(B) - e_{2,3}(B) \leq 2v(B) - 4e(B) + 8f(B) - 2k(B) \leq -1$.
(iv) There are 4 junction vertices in B so $v(B) \leq 4/2$ and $k(B) = 0$. With $e(B) = 4$ and $f(B) \leq 1 + 4/8$, we have $2v(B) - 4e(B) + 8f(B) - 2k(B) - e_{2,3}(B) \leq 2v(B) - 4e(B) + 8f(B) - 2k(B) \leq 0$.

Case 3: B is $K_{2,3}$.

Since G is connected, we know that there is at least one junction vertex in B other than the trivial case that $K_{2,3}$ is the whole graph, which would not be the case since we are considering a graph on more than 5 vertices. Therefore, by Proposition 4.4, we always have $f(B) \leq 2 + 4/8$ and $e(B) = 6$. By assumption, the two exterior vertices adjacent to the degree 2 interior vertex cannot both be junction vertices, so there are four different scenarios.

(i) Neither of the two degree 2 exterior vertex in B is a junction vertex. In this case, since there is at least one junction vertex, we have $v(B) \leq 4 + 1/2$ and $k(B) = 3$. Thus, we have $2v(B) - 4e(B) + 8f(B) - 2k(B) - e_{2,3}(B) \leq 2v(B) - 4e(B) + 8f(B) - 2k(B) \leq -1$.
(ii) One of the two degree 2 exterior vertices in B is a junction vertex. In this case, $v(B) \leq 4 + 1/2$ and $k(B) \geq 2$. Note that at least one of the two degree 3 exterior vertices is not a junction vertex, we also have $e_{2,3}(B) \geq 2$. Thus, we have $2v(B) - 4e(B) + 8f(B) - 2k(B) - e_{2,3}(B) \leq -1$.
(iii) Both of the two degree 2 exterior vertices in B are junction vertices, and B has 2 junction vertices in all. In this case, we have $v(B) \leq 3 + 2/2$ and $k(B) = 1$, $e_{2,3}(B) = 2$. Thus, we have $2v(B) - 4e(B) + 8f(B) - 2k(B) - e_{2,3}(B) \leq 0$.
(iv) Both of the two degree 2 exterior vertices in B are junction vertices, and B has 3 junction vertices in all. In this case, we have $v(B) \leq 2 + 3/2$ and $k(B) = 1$, $e_{2,3}(B) = 1$. Thus, we have $2v(B) - 4e(B) + 8f(B) - 2k(B) - e_{2,3}(B) \leq 0$.

□

4.2. C_8-free graphs.

In this section, we prove

Theorem 1.3. *Let G be a C_8-free planar bipartite graph with $\delta(G) \geq 3$ on n vertices. Then*

$$e_G \leq \frac{5}{3}n - \frac{10}{3}.$$

The equality holds for infinitely many integers n.

4.2.1. *Extremal construction showing sharpness.*

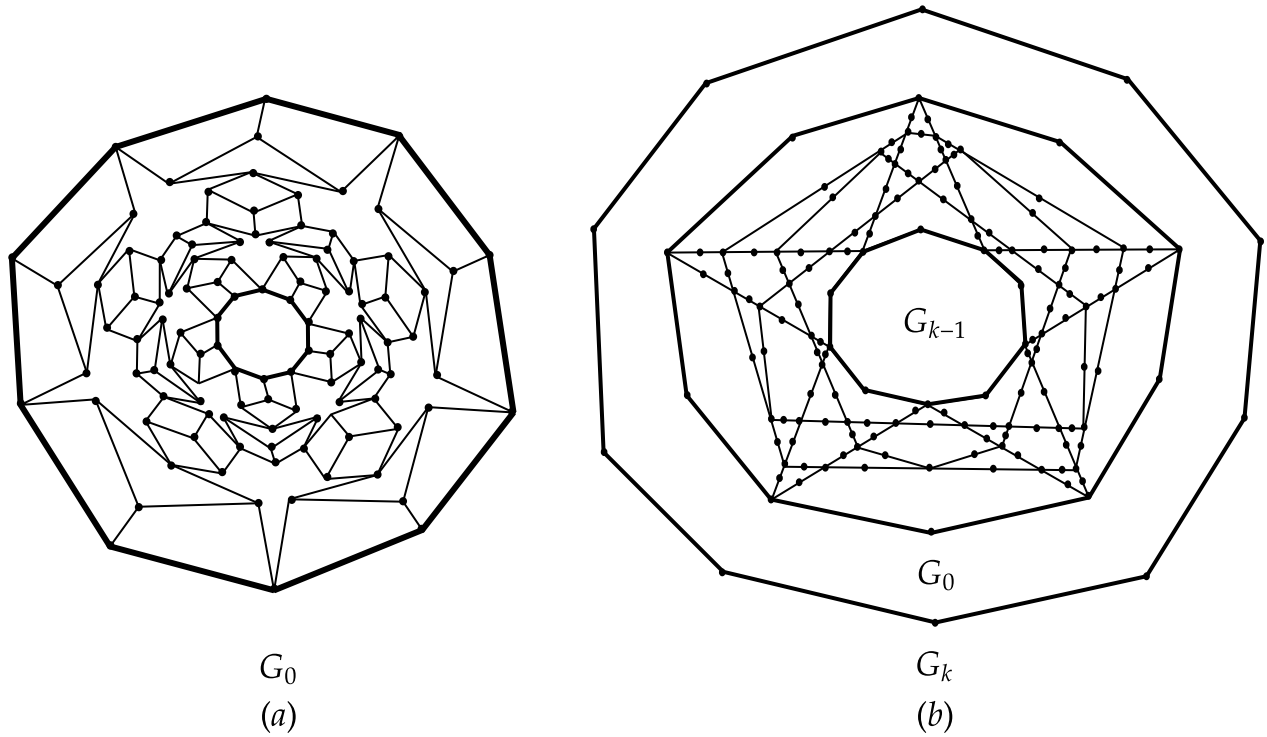

FIGURE 6. Construction of G_k that gives the extremal construction of Theorem 1.3

The extremal construction below shows that the bound in Theorem 1.3 is sharp.

As shown in Figure 6, we construct an extremal plane graph satisfying the assumptions in Theorem 1.3. Let G_0 be the graph depicted in Figure 6(a), and in Figure 6(b), each face of length 6 is actually a Q_7 quadrangular block as shown in Figure 7. We don't draw the interior details for readability considerations.

We construct G_k recursively for any positive integer k via the illustration given in Figure 6(b): the entire graph G_{k-1} is placed into the central decagon of Figure 6(b), and the entire G_0 is then placed between the two given bold decagons of Figure 6(b), in such a way that these are identified with the bold decagons in Figure 6(a). One can check that G_k is bipartite and C_8-free with $270k + 110$ vertices and $450k + 180$ edges, which satisfy that $e_G = 5(v_G - 2)/3$.

Remark. This construction comes from the proof of Lemma 4.8. In the extremal graph, each quadrangular block has 0 "contribution".

4.2.2. *Preparatory propositions.*

Proposition 4.6. *Let G be a C_8-free bipartite plane graph on n vertices with $\delta(G) \geq 3$. A quadrangular block in G contains at most 7 vertices.*

Proof. For a quadrangular block which contains more than 7 vertices, it must be initiated from two adjacent 4-faces sharing only one common edge since $\delta(G) \geq 3$. Adding another 4 face would create a C_8 or a degree 2

vertex with the only exception that the three 4-faces pairwise share exact one common edge, resulting in a quadrangular block with 7 vertices. Adding another 4-face to it in an arbitrary way would create degree 2 vertex or a C_8. □

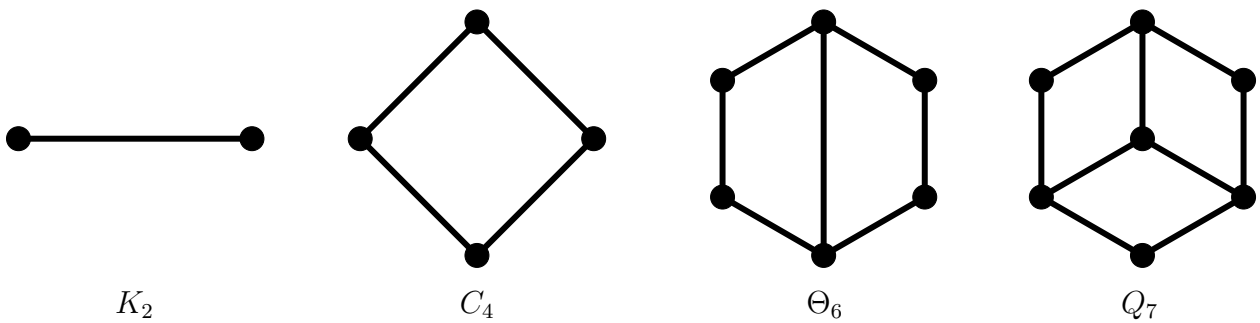

FIGURE 7. All the possible quadrangular blocks in G

Now we describe all the possible quadrangular blocks in G. As shown in Figure 7, other than the trivial quadrangular block K_2, there is one 4-vertex quadrangular block C_4, one 6-vertex quadrangular block Θ_6, and one 7-vertex quadrangular block that is denoted by Q_7.

Proposition 4.7. *Let G be a C_8-free bipartite plane graph on n vertices with $\delta(G) \geq 3$.*

(1) If B is a nontrivial quadrangular block, and its exterior face f has only one common edge with an interior face of B, then f has length at least 10.
(2) If B is Θ_6, and it shares two disjoint exterior edges with an exterior face f, then f has length at least 10.
(3) If B is Θ_6, and it shares three edges with an exterior face f, in which two of them are consecutive, then f has length at least 10.
(4) If B is Θ_6, and it shares two disjoint pairs of consecutive edges with an exterior face f, then f has length at least 10.
(5) If B is Θ_6 or Q_7, and it shares three pairwise disjoint edges with an exterior face f, then f has length at least 10.

Proof.

(1) The exterior face f of B cannot have length 4 by definition 3.1. f cannot have length 6 because together with its adjacent interior face this would give a C_8, and f cannot have length 8 because G is C_8-free. Since G is bipartite and only contains even faces, we know that f has length at least 10.
(2) If the two disjoint exterior edges shared by B and its exterior face f are from two different interior faces, then the conclusion follows from (1). Otherwise, suppose the two disjoint exterior edges are from the interior face f_1, then to avoid multiple edges and making odd cycles, f should have length at least $2 + 2 \times 3 = 8$. Since G is C_8-free, we know that f has length at least 10.
(3) Since $\delta(G) \geq 3$, the pair of consecutive edges belongs to different interior faces. To avoid making odd cycles, f should have length at least $3 + 3 + 2 = 8$. Since G is C_8-free, we know that f has length at least 10.
(4) Since $\delta(G) \geq 3$, both of the two pairs of consecutive edges belong to different interior faces. To avoid making multi-edges or odd cycles, f should have length at least $4 + 2 \times 3 = 10$.
(5) To avoid multi-edges, f should have length at least $3 + 3 \times 2 = 9$. Note that G is a bipartite graph, so f has length at least 10.

□

4.2.3. *Proof of Theorem 1.3.*

Our goal is to show that

Lemma 4.8. *Let G be a C_8-free bipartite plane graph on n vertices with $\delta(G) \geq 3$. Any quadrangular block B in G satisfies*

$$5f(B) - 2e(B) \leq 0.$$

Once we have proved this, we have

$$5f_G - 2e_G = \sum_{B \in \mathcal{Q}} (5f(B) - 2e(B)) \leq 0.$$

Combining this with Euler's formula $v_G - e_G + f_G = 2$ finishes the proof.

Proof. We do casework to proceed with the proof. We distinguish four cases according to B.

Case 1: B is K_2.

Since G is a bipartite planar graph, each face has even length. By definition of quadrangular blocks, we know that each exterior face has length at least 6, so $f(B) \leq 1/6 + 1/6$. With $e(B) = 1$, we have $5f(B) - 2e(B) \leq -1/3$.

Case 2: B is C_4.

Since $\delta(G) \geq 3$ and each vertex in B is of degree 2, we know that all of them are junction vertices. So B has at least 3 exterior faces and at least two of them share only one edge with B, so $f(B) \leq 1 + 2/10 + 2/6$ by Proposition 4.7. With $e(B) = 4$, we have $5f(B) - 2e(B) \leq -1/3$.

Case 3: B is Θ_6.

There are four degree 2 vertices in B, we know that they are junction vertices. So there are at least two edges in B such that each of them is the only edge shared by an interior face of B and an exterior face of B. There are three different scenarios.

(i) There are only four junction vertices. In this case, for any exterior face f of B, the common edges of f and B can be one single edge, two disjoint single edges, a pair of consecutive edges or two pairs of consecutive edges. In any case, by Proposition 4.7, it is easy to check that this exterior face hase length at lesat 10. Therefore, $f(B) \leq 2 + 6/10$. With $e(B) = 7$, we have $5f(B) - 2e(B) \leq -1$.
(ii) There are five junction vertices. In this case, for any exterior face f of B, the common edges of f and B can be one single edge, two disjoint single edges, a pair of consecutive edges or a pair of consecutive edges together with a disjoint single edge. In any case, by Proposition 4.7, it is easy to check that this exterior face hase length at lesat 10. Therefore, $f(B) \leq 2 + 6/10$. With $e(B) = 7$, we have $5f(B) - 2e(B) \leq -1$.
(iii) There are six junction vertices. In this case, for any exterior faces f of B, the common edges of f and B can be one single edge, two disjoint single edges or three pairwise disjoint single edges. In any case by Proposition 4.7, it is easy to check that this exterior face has length at least 10, so $f(B) \leq 2 + 6/10$. Together with $e(B) = 7$, we have $5f(B) - 2e(B) \leq -1$.

Case 4: B is Q_7.

There are three degree 2 vertices in B and they have to be junction vertices. Therefore, for any exterior faces f of B, the common edges of f and B can be one single edge, a pair of consecutive edges, two disjoint single edges, a pair of consecutive edges and a disjoint single edge, three pairwise disjoint single edges. In any case by Proposition 4.7, it is easy to check that this exterior face has length at least 10. So $f(B) \leq 3 + 6/10$, and with $e(B) = 9$, we have $5f(B) - 2e(B) \leq 0$.

□

Remark. Note that in this case, $v(B)$ does not appear in the block-wise contribution formula, and this indicates that the contribution method used here is actually a rewording of the classic discharging method in planar graph theory [5]. One can give a proof using discharging method by assigning an unbalanced discharging according to different quadrangular blocks. Thus, in some sense, the contribution method is an extension of the classic discharging method.

4.3. C_8, C_{10}-free graphs.

By far, using quadrangular blocks, we have studied bipartite planar graphs while forbidding a small cycle to appear as a subgraph. We've also found an interesting result on simultaneously forbidding two small cycles to appear in a bipartite planar graph, which might provide some inspirations for future studies in this field.

Note that in Proposition 4.1 we've already showed that for C_6-free bipartite planar graphs the minimum degree is at most 2, hence we prefer to forbid cycles of length larger than 6 from bipartite planar graphs.

Theorem 1.4. *Let G be a planar bipartite graph on n vertices which does not contain C_8 or C_{10} and let $\delta(G) \geq 3$. Then*

$$e_G \leq \frac{18}{11}n - \frac{84}{11}.$$

The equality holds for infinitely many integers n.

4.3.1. *Extremal construction showing sharpness.*

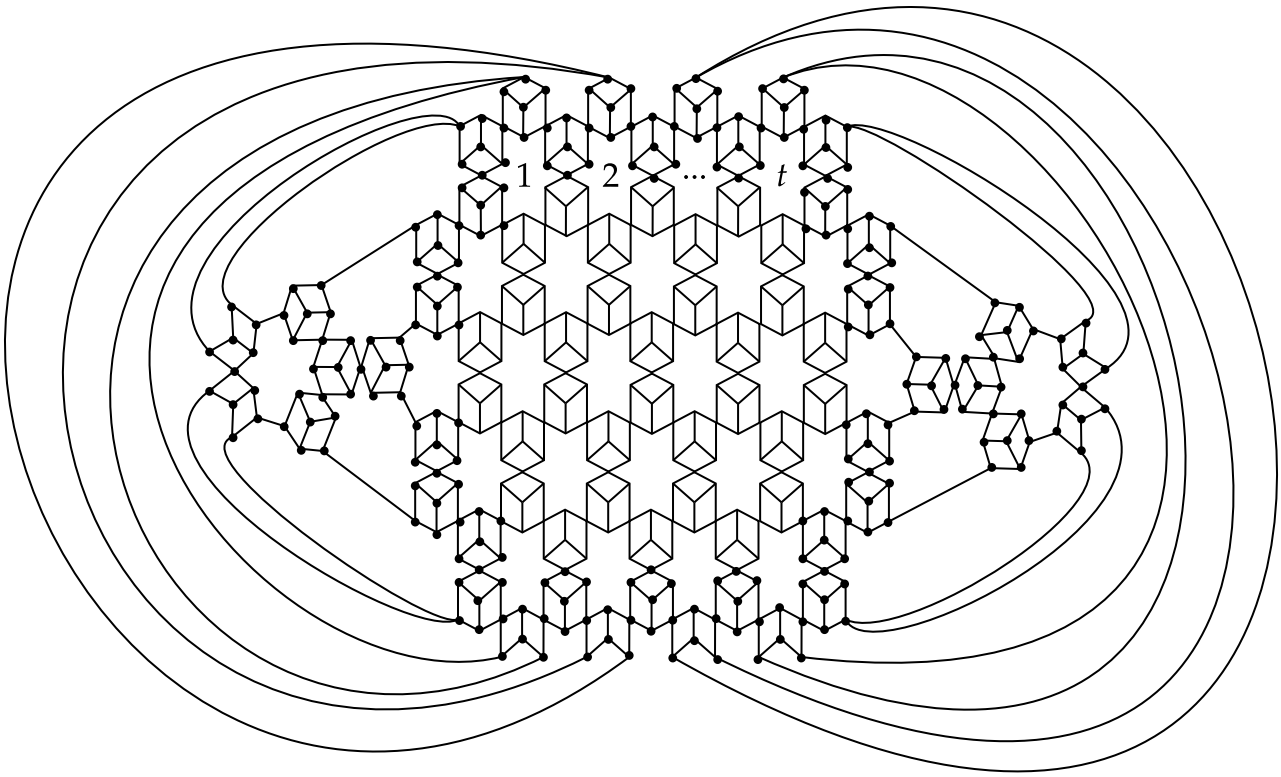

FIGURE 8. The extremal construction of Theorem 1.4.

The extremal construction below shows that the bound in Theorem 1.4 is sharp.

In Figure 8, there are $66t + 155$ vertices and $108t + 246$ edges, where t is any positive integer, which satisfy the bound $e_G = 18v_G/11 - 84/11$.

Remark. This construction comes from the proof of Lemma 4.10. In this construction, we only used quadrangular blocks K_2 and Q_7, and each one of them has 0 "contribution".

4.3.2. *Preparatory propositions.*

For any C_8, C_{10}-free bipartite plane graph G with $\delta(G) \geq 3$, since G is a C_8-free bipartite plane graph with $\delta(G) \geq 3$, by Proposition 4.6, we know that a quadrangular block in G contains at most 7 vertices. Also, it is easy to check that all four quadrangular blocks in Figure 7 are valid quadrangular blocks for G, hence they are the quadrangular blocks for G.

Proposition 4.9. *Let G be a planar bipartite graph on n vertices which does not contain C_8 or C_{10} and let $\delta(G) \geq 3$. If there exists a 6-face in G, we can always add another edge to G to get G' such that G' is a planar bipartite graph on n vertices which does not contain C_8 or C_{10} and $\delta(G') \geq 3$.*

Proof. Suppose that there is a face f of length 6 in G, any face adjacent to f must have length at least 12, since $\delta(G) \geq 3$ and C_4, C_6 sharing an edge with C_6 creates a C_8, C_{10}, respectively, and G is C_8, C_{10}-free. Therefore, we can safely add a chord in f to make f into a quadrangular block Θ_6 without creating any C_8 or C_{10} to get G'. □

By Proposition 4.9, it suffices to prove the theorem for graphs which do not have 6-faces. As for graphs which do have 6-faces, we can keep adding extra edges to it until there is no 6-faces and the proof for the resulting graph yields the proof for the original graph.

4.3.3. *Proof of Theorem 1.4.*

Now our goal is to prove the following lemma.

Lemma 4.10. *Let G be a plane bipartite graph on n vertices which does not contain C_8 or C_{10} and let $\delta(G) \geq 3$. Assume that G does not have 6-faces. Any quadrangular block B in G satisfies*

$$24v(B) - 31e(B) + 42f(B) \leq 0.$$

Once we have proved this, we have

$$24v_G - 31e_G + 42f_G = \sum_{B \in \mathcal{Q}} (24v(B) - 31e(B) + 42f(B)) \leq 0.$$

Combining this with Euler's formula $v_G - e_G + f_G = 2$ finishes the proof.

Proof. For any quadrangular block B, each exterior face of B cannot have length 4 by definition of quadrangular blocks, and it cannot have length $6, 8, 10$ by assumption. So the length of each exterior face is at least 12, hence for non-trivial quadrangular blocks, the contribution of an exterior edge to faces is at most $1/12$. Now we do casework to proceed with the proof.

Case 1: B is K_2.

Since $\delta(G) \geq 3$, B has 2 junction vertices, so $v(B) \leq 1/2 + 1/2$. For face contribution we have $f(B) \leq 1/12 + 1/12$. With $e(B) = 1$, we have $24v(B) - 31e(B) + 42f(B) \leq 0$.

Case 2: B is C_4.

Since $\delta(G) \geq 3$, all four vertices of B are junction vertices, so $v(B) \leq 4/2 = 2$. There is an interior face and four exterior edges of B, so we have $f(B) \leq 1 + 4/12 = 4/3$. With $e(B) = 4$, we obtain $24v(B) - 31e(B) + 42f(B) \leq -20$.

Case 3: B is Θ_6.

Since $\delta(G) \geq 3$, we have at least 4 junction vertices, so $v(B) \leq 2 + 4/2 = 4$, $e(B) = 7$. There are two interior faces and six exterior edges of B, so $f(B) \leq 2 + 6/12 = 5/2$. With $e(B) = 7$ we have $24v(B) - 31e(B) + 42f(B) \leq -16$.

Case 4: B is Q_7.

There are at least 3 junction vertices, so $v(B) \leq 4 + 3/2 = 11/2$. With $e(B) = 9$ and $f \leq 3 + 6/12 = 7/2$, we have $24v(B) - 31e(B) + 42f(B) \leq 0$. □

5. Quadrangular blocks in triangle-free graphs

All graphs considered in this section are triangular-free graphs.

5.1. C_6-free graphs.

In this section, we prove

Theorem 1.5. *Let G be a C_6-free triangle-free planar graph with $\delta(G) \geq 3$ on n vertices. Then*

$$e_G \leq \left\lfloor \frac{9}{5}n - 4 \right\rfloor.$$

The equality holds for infinitely many integers n.

5.1.1. *Extremal construction showing sharpness.*

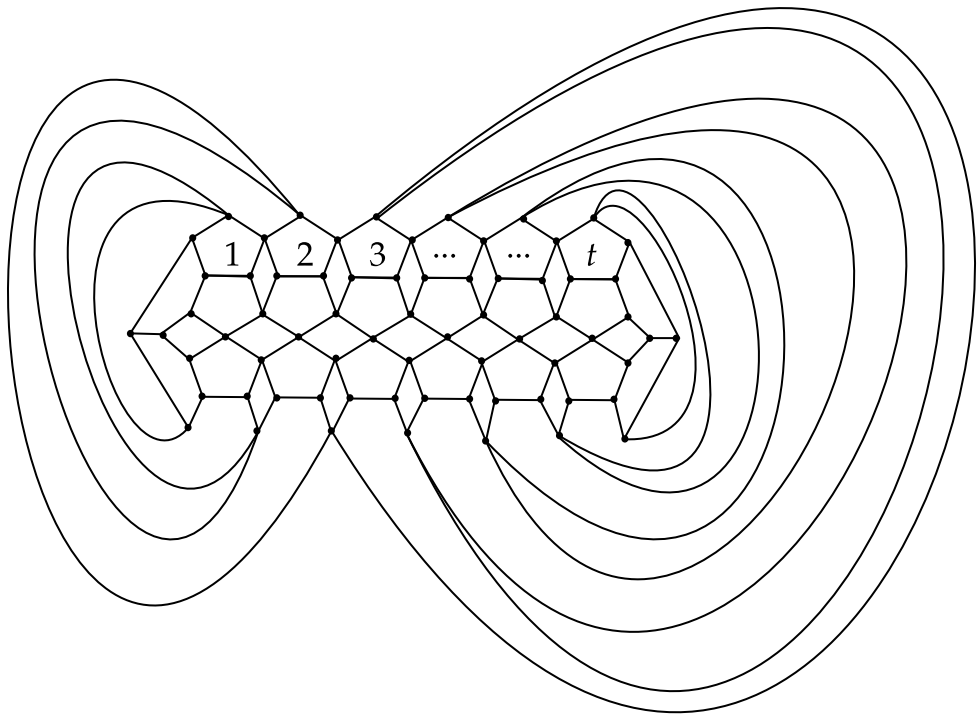

FIGURE 9. The extremal construction of Theorem 1.5

The extremal construction below shows that the bound in Theorem 1.5 is sharp.

In Figure 9, there are $10t + 8$ vertices and $18t + 10$ edges where t is any positive integer, which satisfy that $e_G = \lfloor 9v_G/5 - 4 \rfloor$.

Remark. This construction comes from the proof of Lemma 5.3. In the extremal construction, other than eight trivial quadrangular blocks K_2, each quadrangular block has 0 "contribution".

5.1.2. *Preparatory propositions.*

Proposition 5.1. *A quadrangular block in a C_6-free triangle-free plane graph G with $\delta(G) \geq 3$ contains at most 4 vertices.*

Proof. For a quadrangular block which contains more than 4 vertices, by the generating algorithm of a quadrangular block, it must be initiated from two adjacent 4-faces and they share only one edge as $\delta(G) \geq 3$, which gives a C_6, hence a contradiction. □

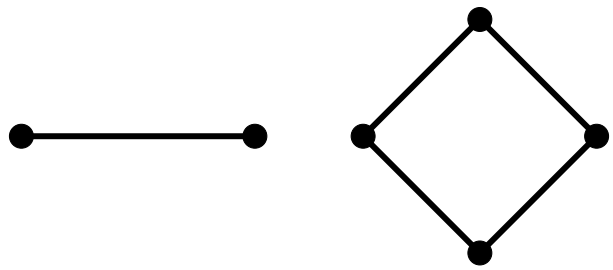

Now we describe all the possible quadrangular blocks in G. As shown in Figure 10, other than the trivial quadrangular block K_2, there is only one quadrangular block on 4 vertices, which is C_4.

K_2 C_4

FIGURE 10. All the possible quadrangular blocks in G

The following proposition is useful in the proof.

Proposition 5.2. *Let G be a C_6-free triangle-free plane graph on n vertices with $\delta(G) \geq 3$, then its exterior faces have length at least 5.*

Proof. Since G is triangle-free, its exterior faces cannot have length 3. By definition of quadrangular blocks, exterior faces cannot have length 4. So each exterior face has length at least 5. □

5.1.3. *Proof of Theorem 1.5.*

Our goal is to show that

Lemma 5.3. *Let G be a C_6-free triangle-free plane graph on n vertices with $\delta(G) \geq 3$. Any quadrangular block B in G satisfies*

$$v(B) - 5e(B) + 10f(B) \leq 0.$$

Once we have proved this, we have

$$v_G - 5e_G + 10f_G = \sum_{B \in \mathcal{Q}} (v(B) - 5e(B) + 10f(B)) \leq 0.$$

Combining this with Euler's formula $v_G - e_G + f_G = 2$ gives $e_G \leq 9n/5 - 4$. Note that e_G is an integer, the proof is finished.

Proof. We do casework to proceed with the proof. We distinguish the cases according to B.

Case1: B is K_2.

Since $\delta(G) \geq 3$ we know that both vertices are junction vertices, so $v(B) \leq 1/2 + 1/2$. By Proposition 5.2 we know that $f(B) \leq 1/5 + 1/5$. With $e_G = 1$ we have $v(B) - 5e(B) + 10f(B) \leq 0$.

Case2: B is C_4.

Since $\delta(G) \geq 3$ we know that all of the vertices in B are junction vertices, so $v(B) \leq 4 \times 1/2$. By Proposition 5.2 we know that $f(B) \leq 1 + 4/5$. With $e_G = 4$ we have $v(B) - 5e(B) + 10f(B) \leq 0$. □

5.2. **C_8-free graphs.**

In this section, we prove

Theorem 1.6. *Let G be a C_8-free triangle-free planar graph with $\delta(G) \geq 3$ on n vertices. Then*

$$e_G \leq \frac{81}{44}n - \frac{105}{22}.$$

5.2.1. *A construction showing a lower bound of maximum number of edges.*

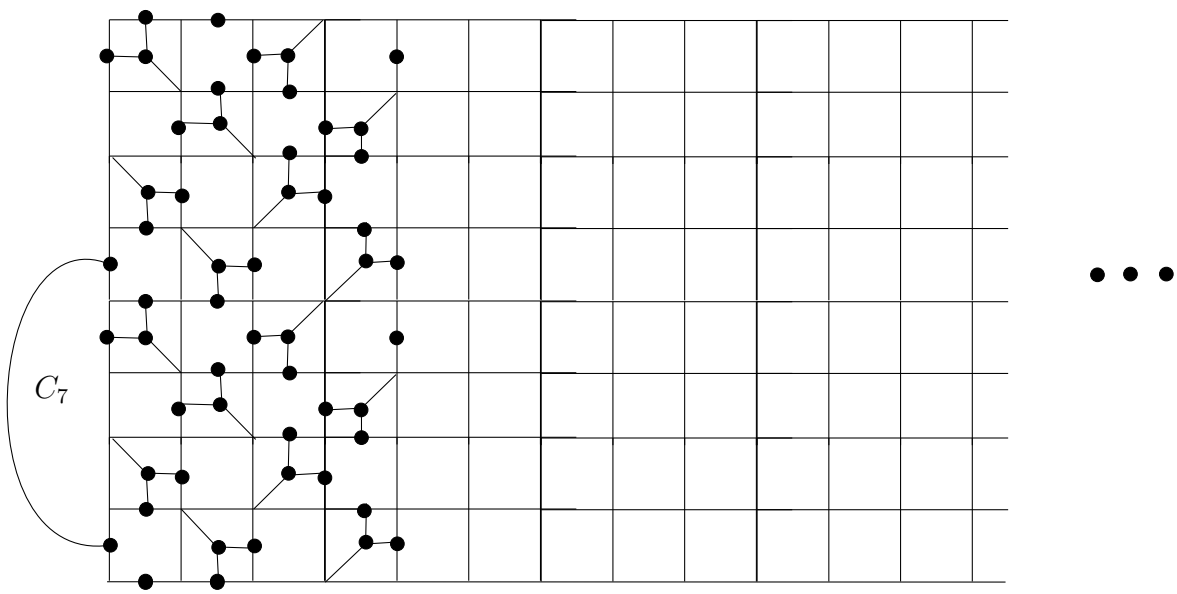

FIGURE 11. A construction of C_8-free triangle-free plane graphs

The construction below shows that for infinitely many n, there exists a C_8-free triangle-free planar graph on n vertices with

$$e_G \geq \frac{9}{5}n - \frac{38}{5}.$$

In the construction, the top row of vertices are correspondingly identified with the bottom row of vertices. There are $20t + 12$ vertices and $36t + 14$ vertices in the construction, where $4t$ is the number of columns for any positive integer t. These satisfy that $e_G = 9n/5 - 38/5$.

5.2.2. *Preparatory propositions.*

Proposition 5.4. *A quadrangular block in a C_8-free triangle-free plane graph contains at most 7 vertices.*

Proof of this proposition is exactly the same as the proof of Proposition 4.6.

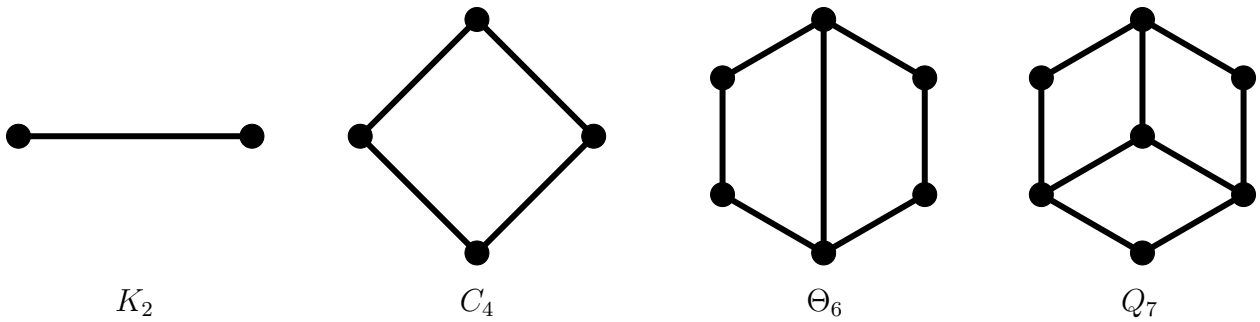

FIGURE 12. All the possible quadrangular blocks in G.

Now we describe all the possible quadrangular blocks in G. As shown in Figure 12, other than the trivial quadrangular block K_2, there is one 4-vertex quadrangular block C_4, one 6-vertex quadrangular block Θ_6, and one 7-vertex quadrangular block that is denoted by Q_7.

The following proposition is useful in the proof.

Proposition 5.5. *Let G be a C_8-free triangle-free plane graph on n vertices with $\delta(G) \geq 3$.*

(1) If B is a nontrivial quadrangular block, then none of the exterior faces can have length 6.
(2) If B is Θ_6 or Q_7, then at most one of its exterior faces can be a 5-face sharing exactly two consecutive edges with B.
(3) No two 5-faces can be adjacent.

Proof.

(1) Suppose one exterior face f of a nontrivial quadrangular block B is of length 6, then either together with its adjacent interior 4-face of B, we get a cycle of length 8, or we get a degree 2 vertex, or else we have a triangle in the graph, contradiction.
(2) If there are two exterior 5-faces f_1, f_2 of B, each sharing exactly two consecutive edges with B, then the boundary of $f_1 \cup B \cup f_2$ forms a C_8.
(3) If two 5-faces share exactly one edge, they would form a C_8, contradiction. If they share more than one common edge, then they will create a multiple edge, or a triangle, or a degree 2 vertex, hence contradiction.

□

5.2.3. *Proof of Theorem 1.6.*

Our main goal is to show that

Lemma 5.6. *Let G be a C_8-free triangle-free plane graph on n vertices with $\delta(G) \geq 3$. Any quadrangular block B in G satisfies*

$$24v(B) - 61e(B) + 105f(B) \leq 0.$$

.

Once we have proved this, we have

$$24v_G - 61e_G + 105f_G = \sum_{B \in \mathcal{Q}} (24v(B) - 61e(B) + 105f(B)) \leq 0.$$

Combining this with Euler's formula $v_G - e_G + f_G = 2$ finishes the proof.

Proof. We do casework to proceed with the proof. We distinguish the cases according to B.

Case 1: B is K_2.

Since $\delta(G) \geq 3$, we know that each vertex of B is contained in at least two quadrangular blocks, which means both of them have to be junction vertices, so we have $v(B) \leq 1$. By Proposition 5.5, we know that no two 5-faces can be adjacent, so one of the faces containing the only edge of B has length at least 5 and the other has length at least 6. Suppose both exterior faces of B do not have length 6, then we know that $f(B) \leq 1/5 + 1/7$. With $e(B) = 1$, we have $24v(B) - 61e(B) + 105f(B) \leq -1$.

If there is an exterior face f of B having length 6, then $f(B) \leq 1/5 + 1/6$. By Proposition 5.5, each block having f as an exterior face must be K_2. Thus, the two junction vertices of B are both shared by at least three quadrangular blocks, which yields $v(B) \leq 2/3$. With $e(B) = 1$, we have $24v(B) - 61e(B) + 105f(B) \leq -13/2$.

Case 2: B is C_4.

Since all of the four vertices in B have degree 2, we know all of them are junction vertices. So we have $v(B) \leq 4/2 = 2$. There is only one interior face in B and each exterior face of B has length at least 5 so we have $f(B) \leq 1 + 4/5$. With $e(B) = 4$, we have $24v(B) - 61e(B) + 105f(B) \leq -7$.

Case 3: B is Θ_6.

Four of the vertices in B have degree 2, so we know they must be junction vertices, while each of the other two degree 3 vertices can either be a junction vertex or not. We consider 2 different scenarios.

(i) There are exactly 4 junction vertices in B. In this case, we have $v(B) \leq 2 + 4/2$. Note that now there are two pairs of consecutive exterior edges. If they lie in the same exterior face, then it's easy to check this face has length at least 7. If they lie in different exterior faces, then by Proposition 5.5 we know that at most one of the two faces can have length 5. So, at least one of those two faces have length at least 7. We then have $f(B) \leq 2 + 2/7 + 4/5$. With $e(B) = 7$, we have $24v(B) - 61e(B) + 105f(B) \leq -7$.
(ii) There are 5 or 6 junction vertices. We have $v(B) \leq 1 + 5/2$ and $f(B) \leq 2 + 6/5$. With $e(B) = 7$ we have $24v(B) - 61e(B) + 105f(B) \leq -7$.

Case 4: B is Q_7.

We always have $e(B) = 9$ in this case. Three of the exterior vertices in B have degree 2, so we know they must be junction vertices. Now we consider 3 different scenarios.

(i) There are exactly 3 junction vertices in B. In this case, we have $v(B) \leq 4 + 3/2$. By Proposition 5.5 we know that at most one of the three exterior faces containing two consecutive exterior edges has length 5. Thus, we have $f(B) \leq 3 + 2/5 + 4/7$. We then can see $24v(B) - 61e(B) + 105f(B) \leq 0$.
(ii) There are 4 junction vertices in B. In this case, we have $v(B) \leq 3 + 4/2$. We know that at most one of the two exterior faces containing a pair of consecutive exterior edges has length 5, so we have $f(B) \leq 3 + 4/5 + 2/7$, which gives $24v(B) - 61e(B) + 105f(B) \leq 0$.
(iii) There are 5 or 6 junction vertices in B. In this case, we have $v(B) \leq 2 + 5/2$ and $f(B) \leq 3 + 6/5$. Those give us $24v(B) - 61e(B) + 105f(B) \leq 0$.

□

Remark. It's easy to see that there is no graph only containing Q_7 quadrangular blocks, so the upper bound we have now is not sharp. It's still open how to improve it.

Acknowledgements

This paper was written under the auspices of the Budapest Semesters in Mathematics program during the Spring of 2022. The research of Győri was partially supported by the National Research, Development and Innovation Office NKFIH, grants K132696, SNN135643.

References

[1] Chris Dowden. "Extremal C_4-Free/C_5-Free Planar Graphs". In: *Journal of Graph Theory* 83.3 (2016), pp. 213–230.

[2] Debarun Ghosh, Ervin Győri, Ryan R Martin, Addisu Paulos, and Chuanqi Xiao. "Planar Turán number of the 6-cycle". In: *arXiv preprint arXiv:2004.14094* (2020).

[3] Debarun Ghosh, Ervin Győri, Addisu Paulos, Chuanqi Xiao, and Oscar Zamora. "Planar Turán Number of the Θ_6". In: *arXiv preprint arXiv:2006.00994* (2020).

[4] Yongxin Lan, Yongtang Shi, and Zi-Xia Song. "Extremal Theta-free planar graphs". In: *Discrete Mathematics* 342.12 (2019), p. 111610.

[5] Douglas B West. *Combinatorial mathematics*. Cambridge University Press, 2020.

Alfréd Rényi Institute of Mathematics, Budapest, Hungary

Email address: gyori@renyi.hu

Middlebury College, Middlebury, VT 05753, United States

Email address: xianzhiw@middlebury.edu

School of Mathematical Sciences, Fudan University, Shanghai, China 200433

Email address: zeyuzheng19@fudan.edu.cn